How many days have passed this month?

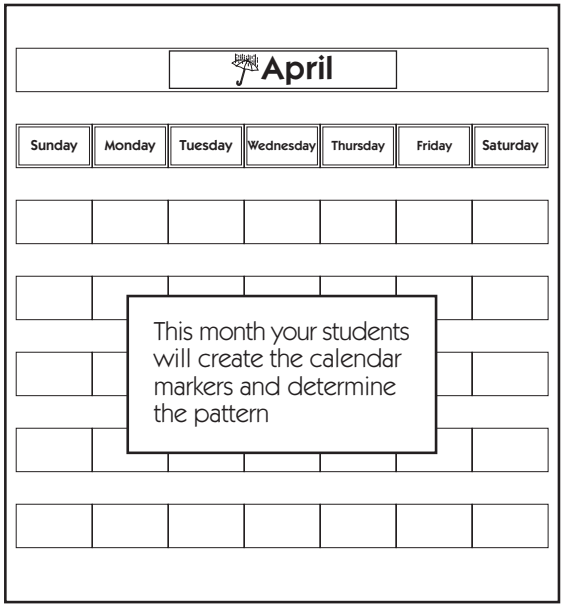

Calendar Grid

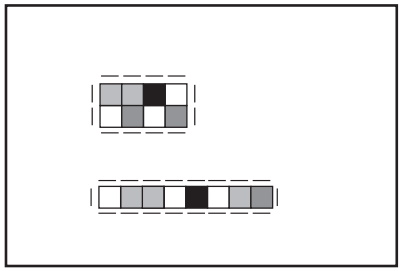

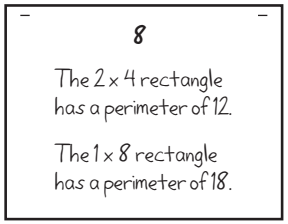

Magnetic Tile

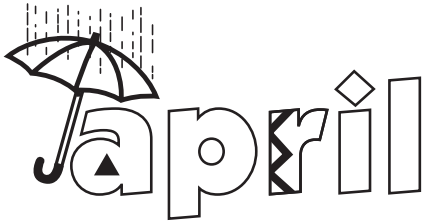

*Follow instructions as written in Supplement A5 Activity 4 for April using a variety of strategies.

How many days have we been in school?

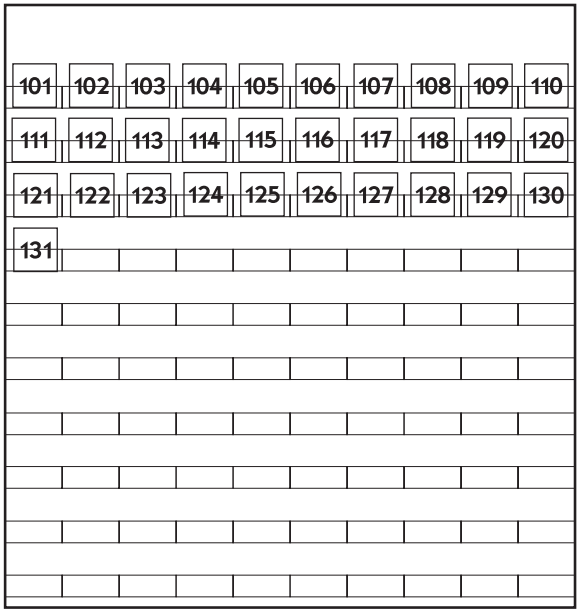

Hundreds Grid

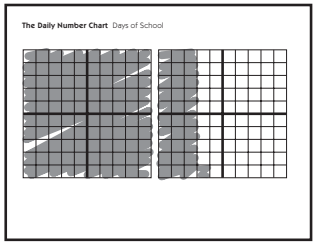

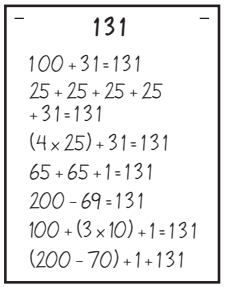

Daily Number Chart

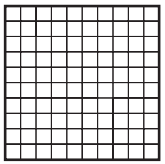

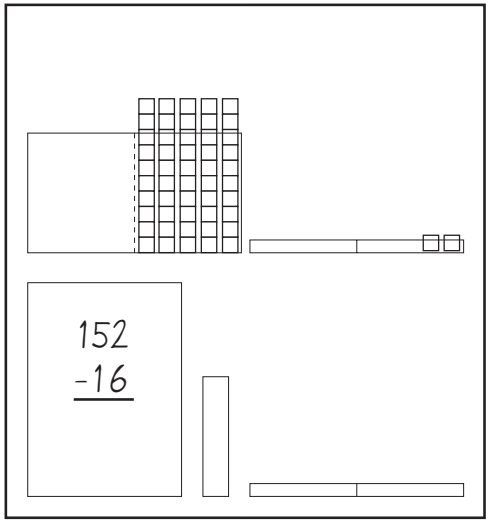

The Base Ten Bank

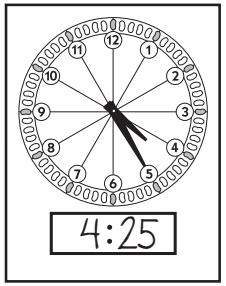

Bean Clock